Counting in Tens - A

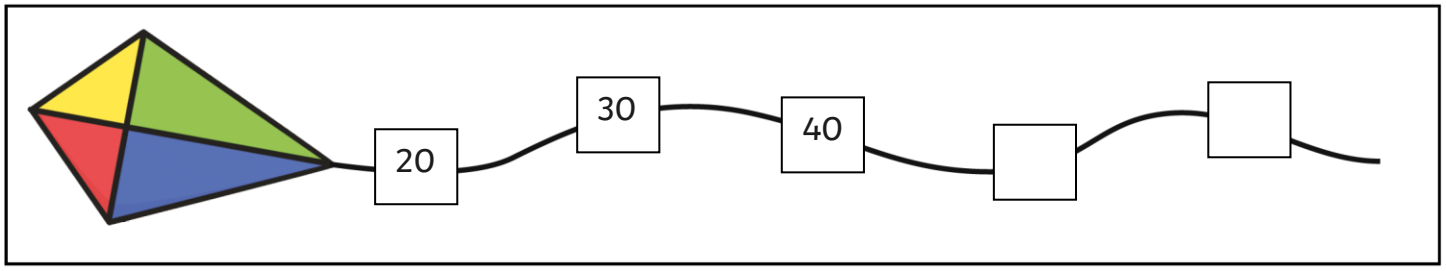

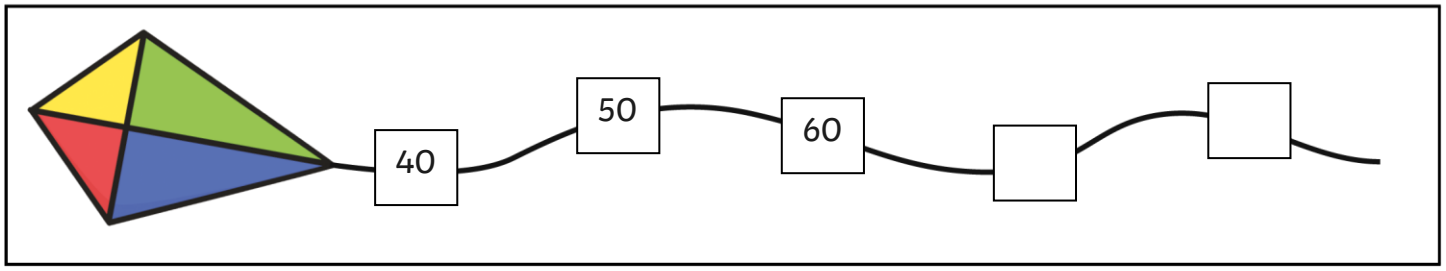

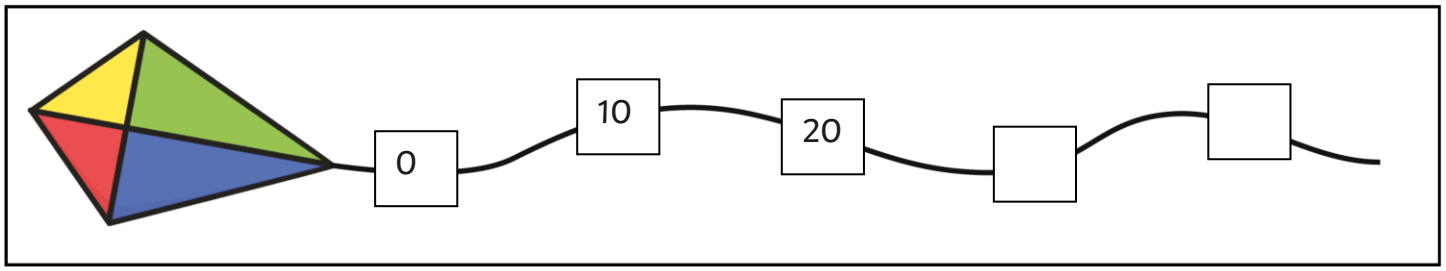

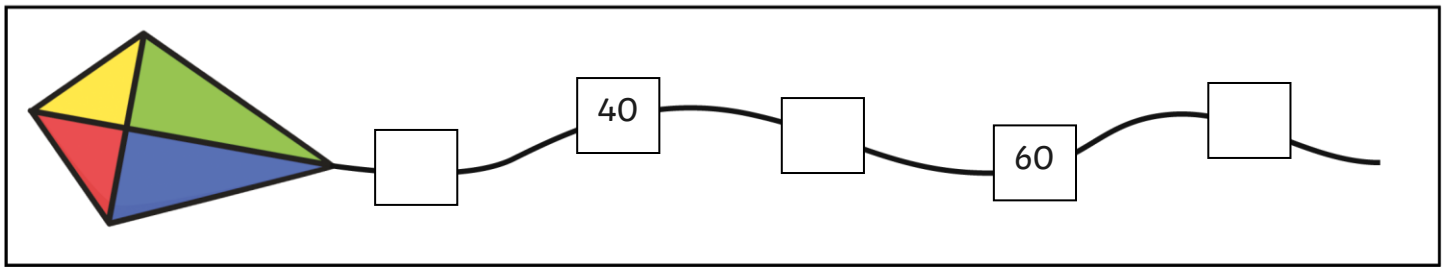

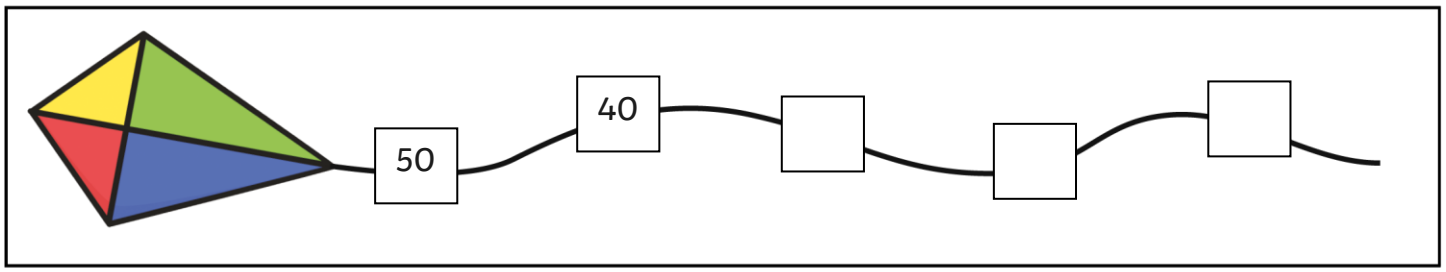

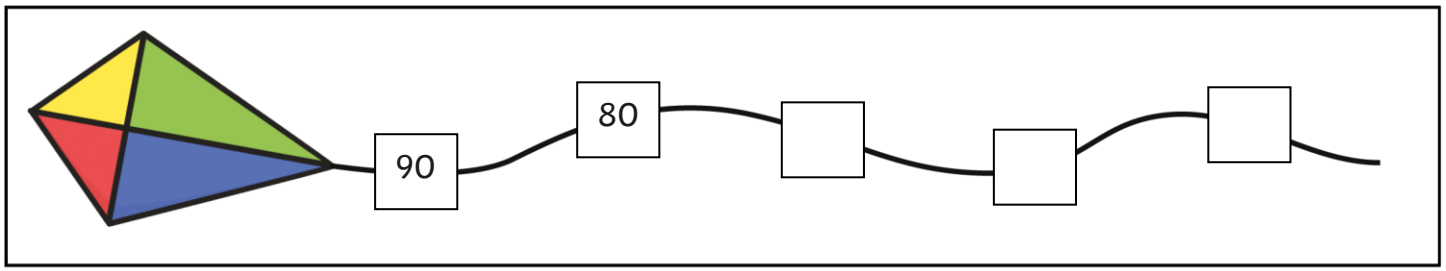

Fill in the missing numbers. Use this number line to help you:

10	20	30	40	50	60	70	80	90	100

Adding Tens - B

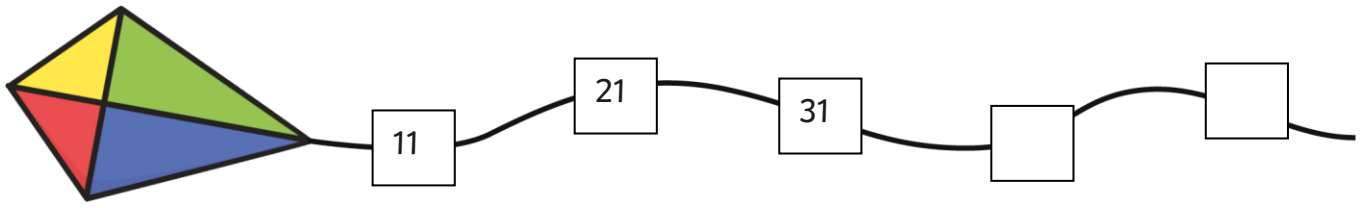

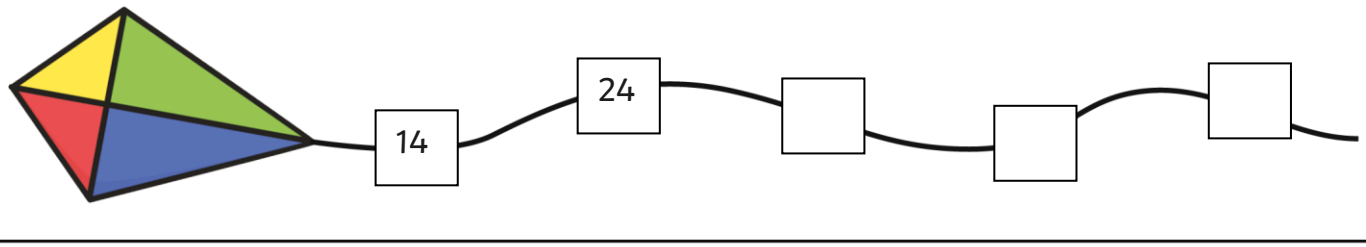

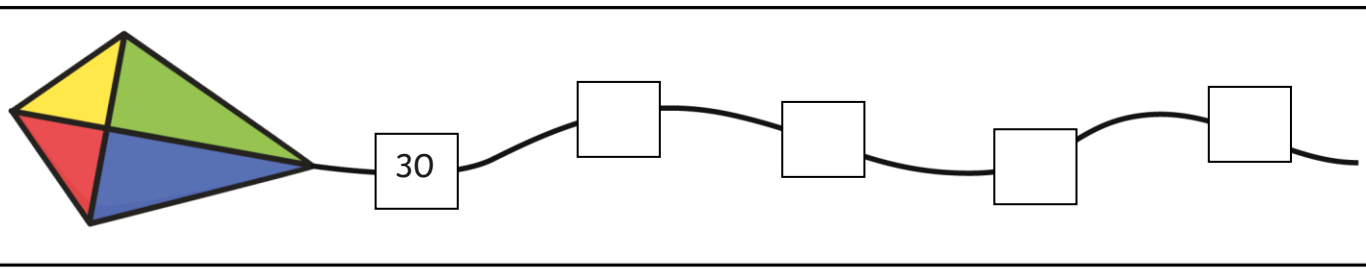

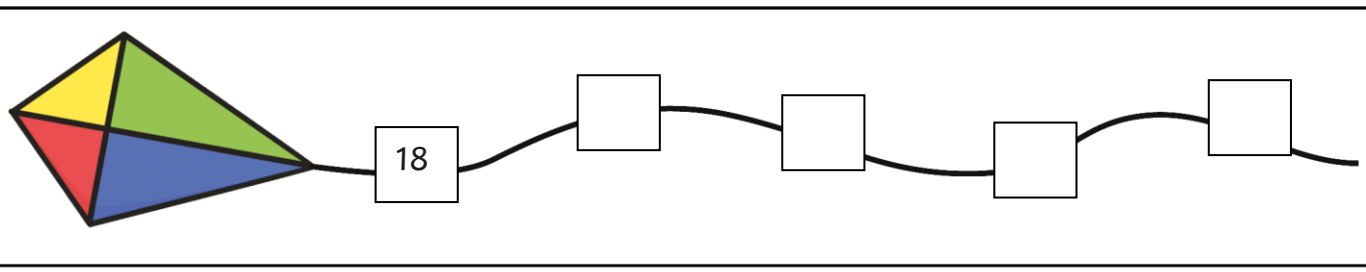

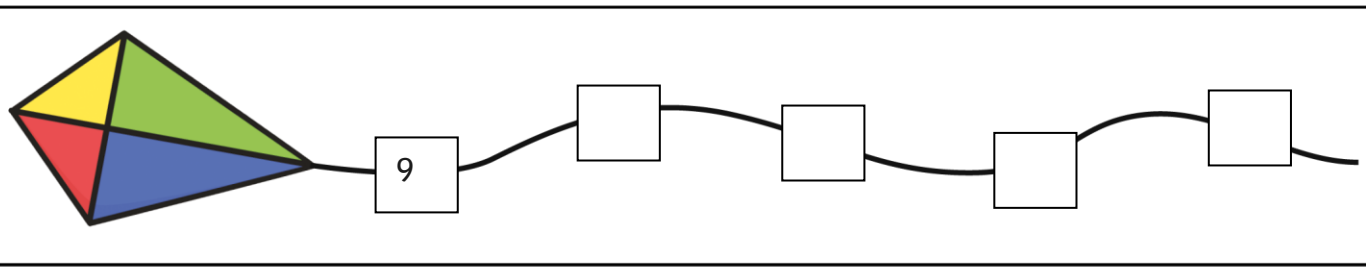

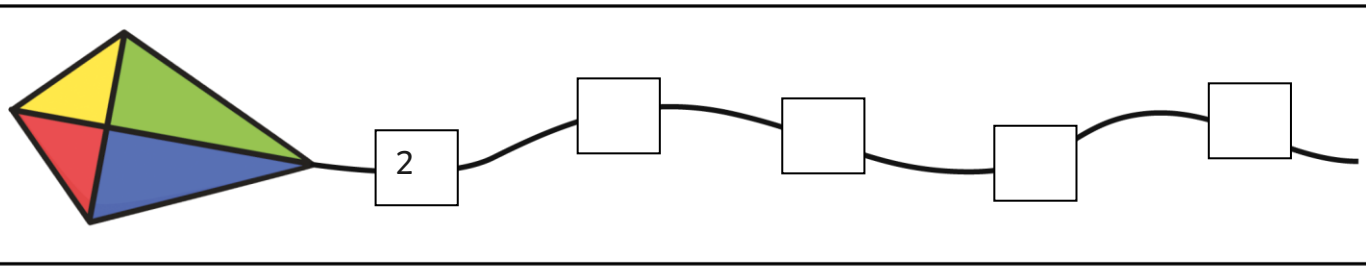

Fill in the missing numbers.

Adding Tens - C

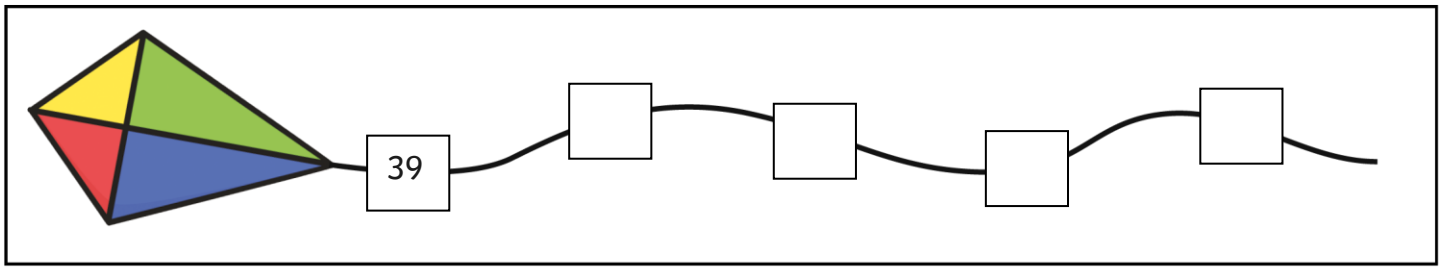

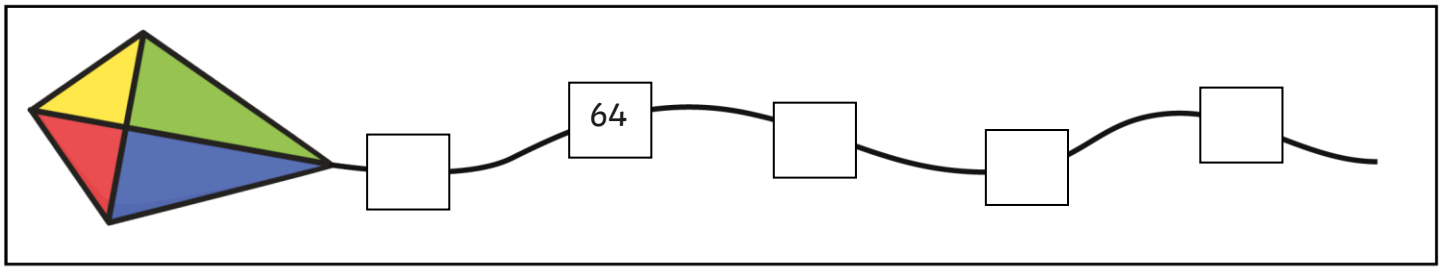

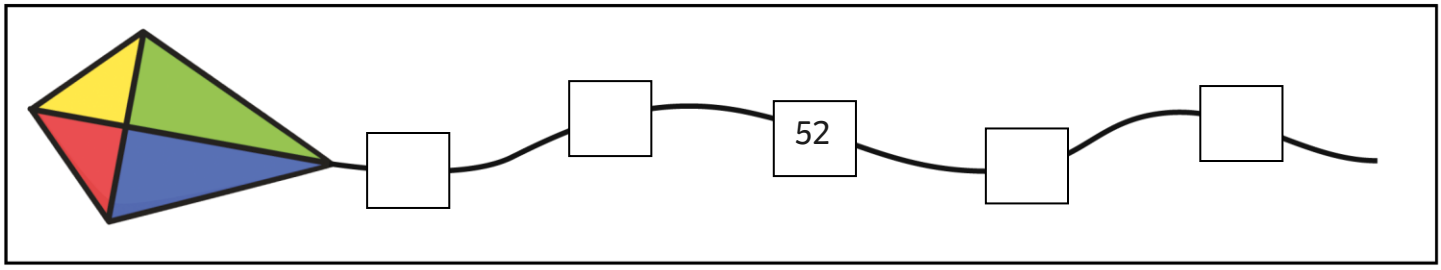

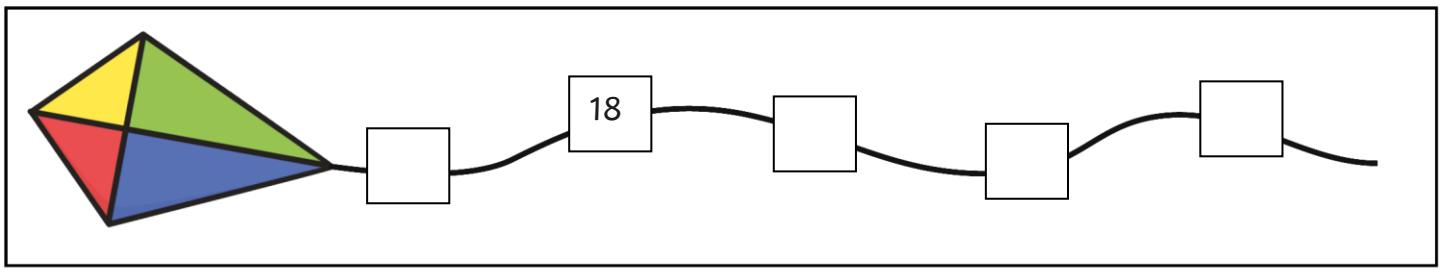

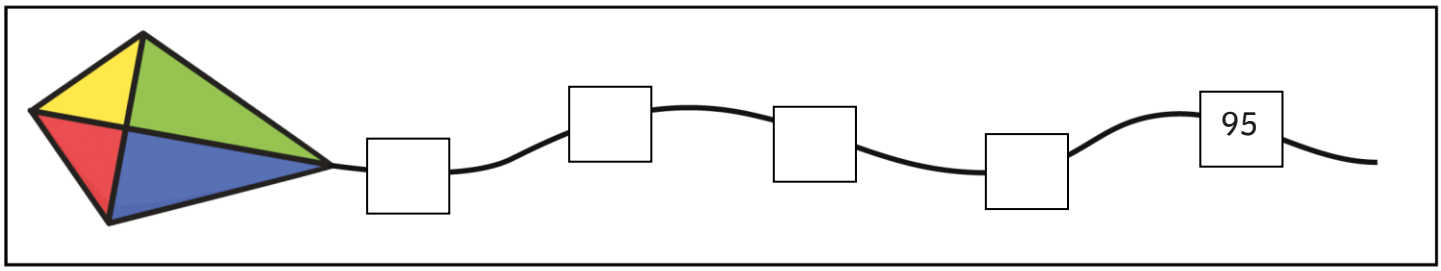

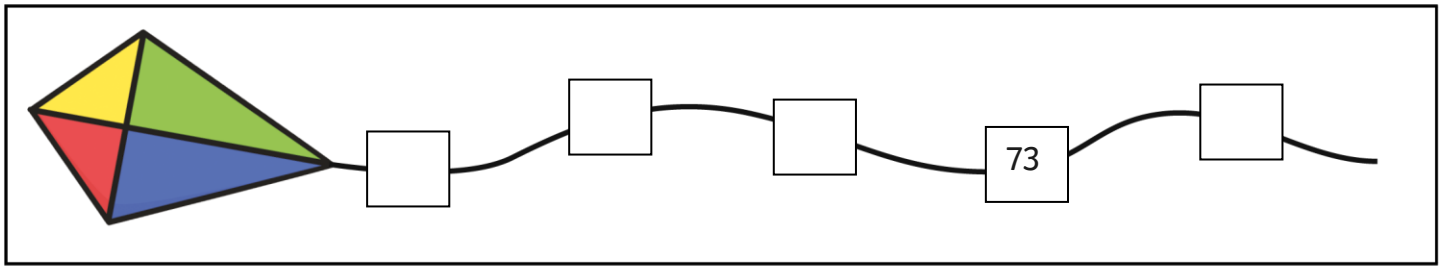

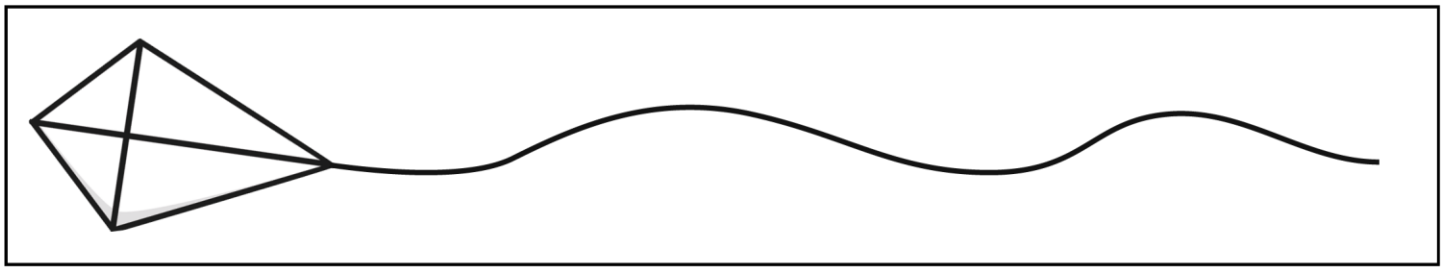

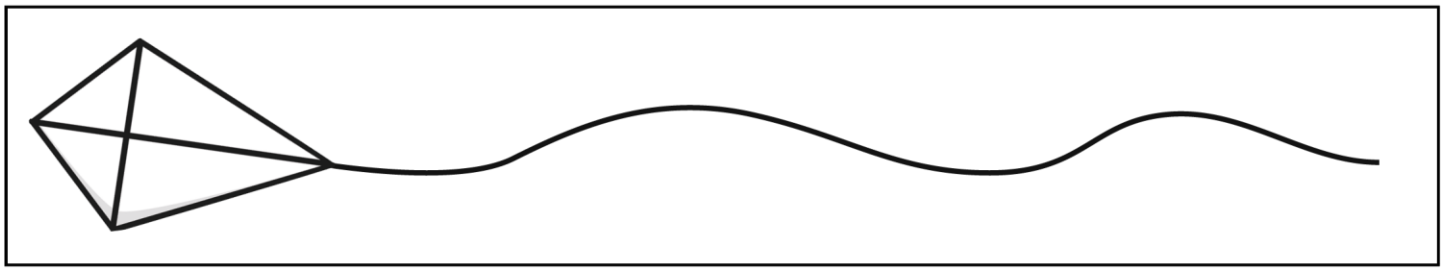

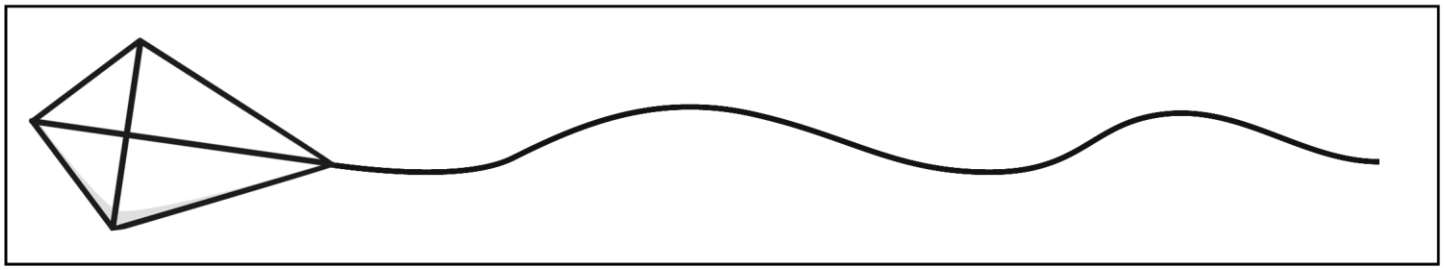

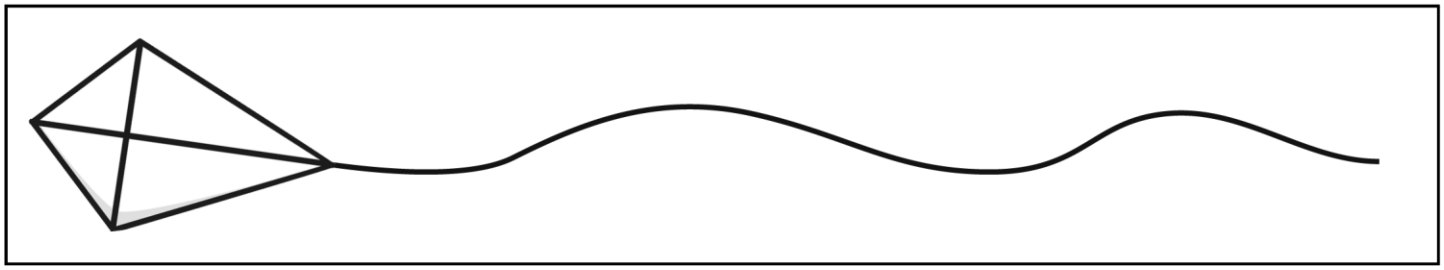

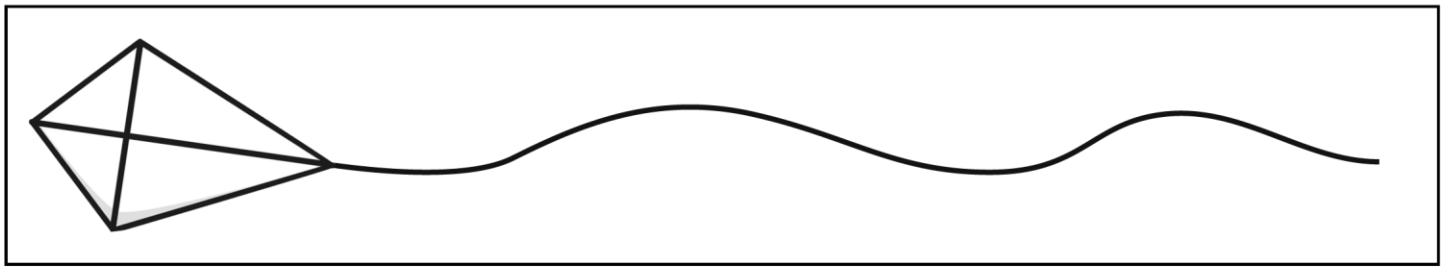

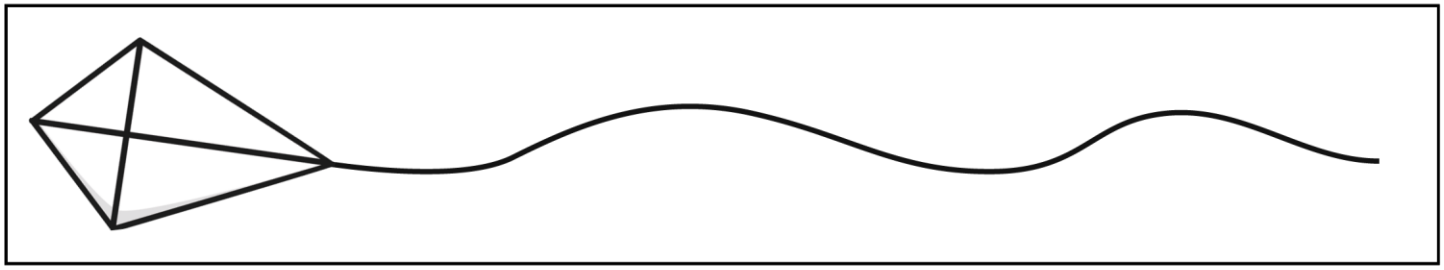

Fill in the missing number

visit twinkl.com