1

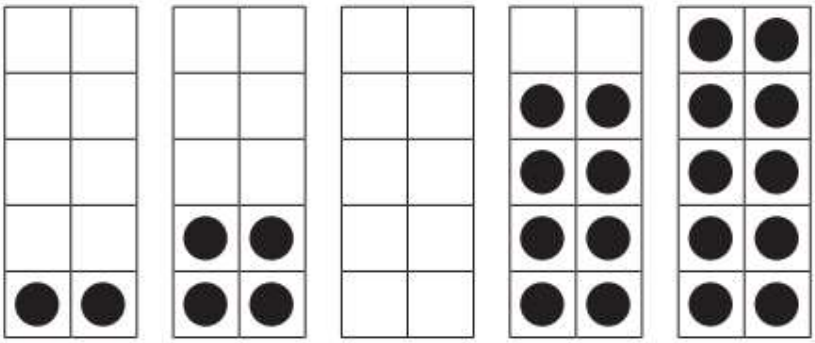

Draw counters to complete the number pattern.

2

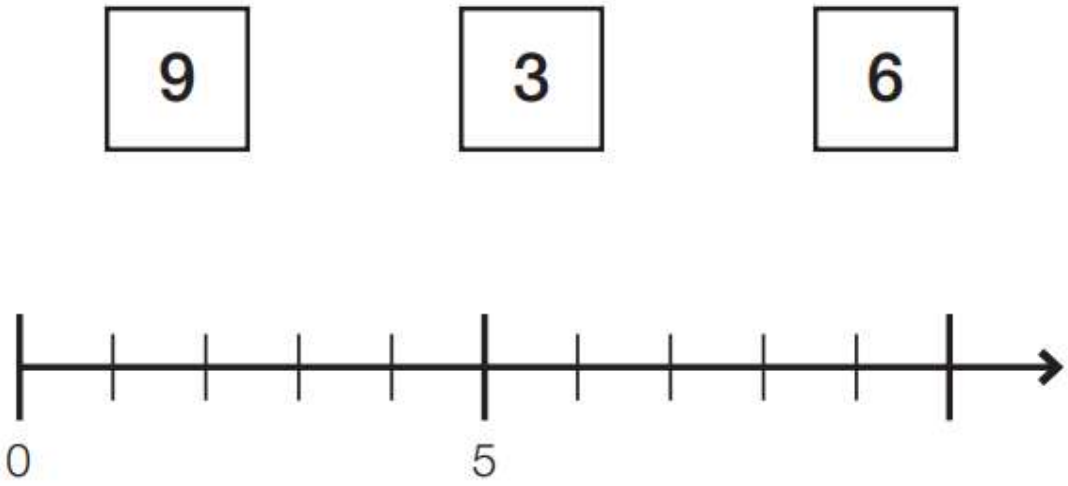

Write the numbers in the correct place on the number line.

3

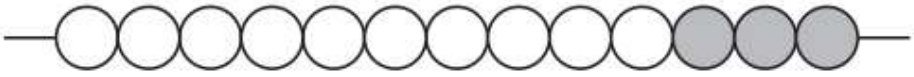

Kat makes a number on the bead string.

What is one **more** than Kat's number?

Complete the sentence.

18 is one more than ☐

4

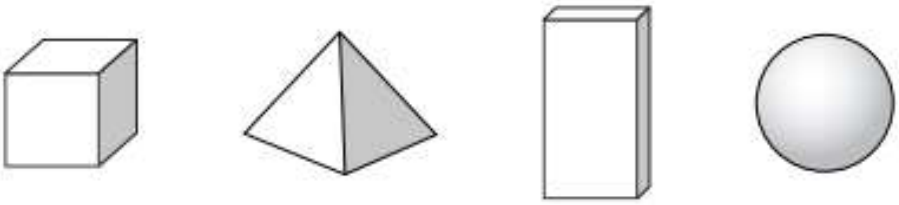

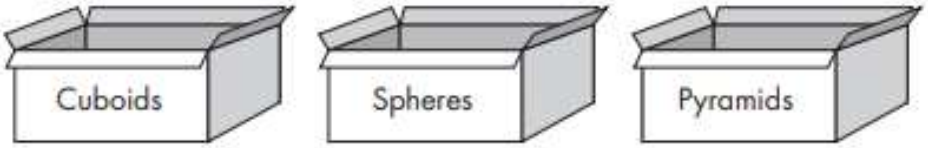

Andy is tidying away some 3D shapes.

Draw lines to show which box each shape should be put in.

5

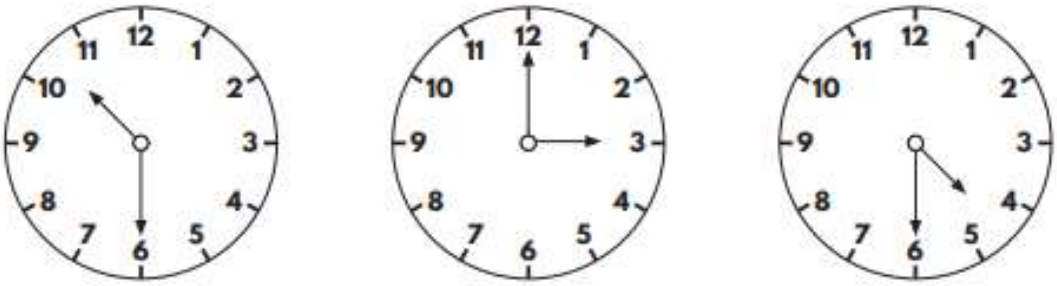

Draw lines to match the clocks to the correct times.

half past 4	half past 10	3 o'clock

6

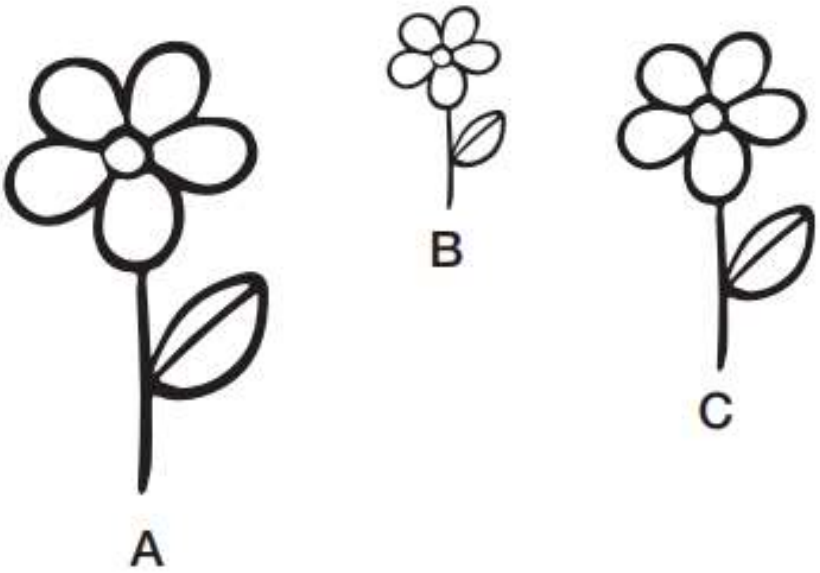

Complete the sentences.

The tallest flower is _____

_____ is shorter than _____

7

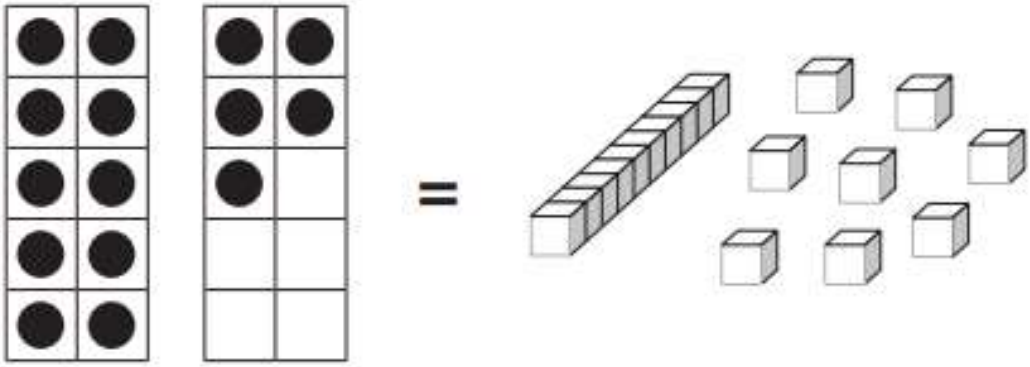

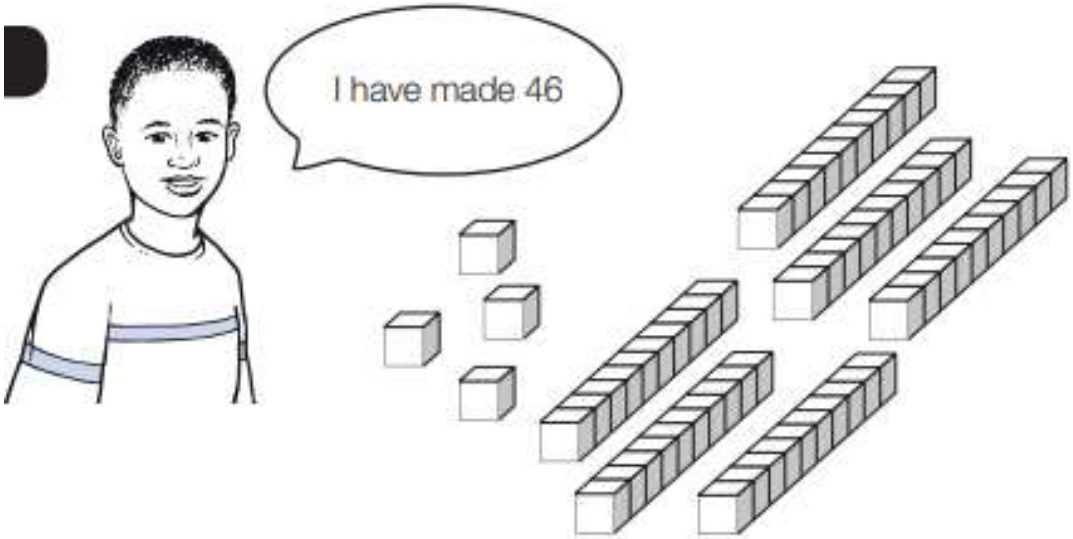

Draw counters on the ten frame to make the statement correct.

Andy is **wrong**.

What number has Andy made?

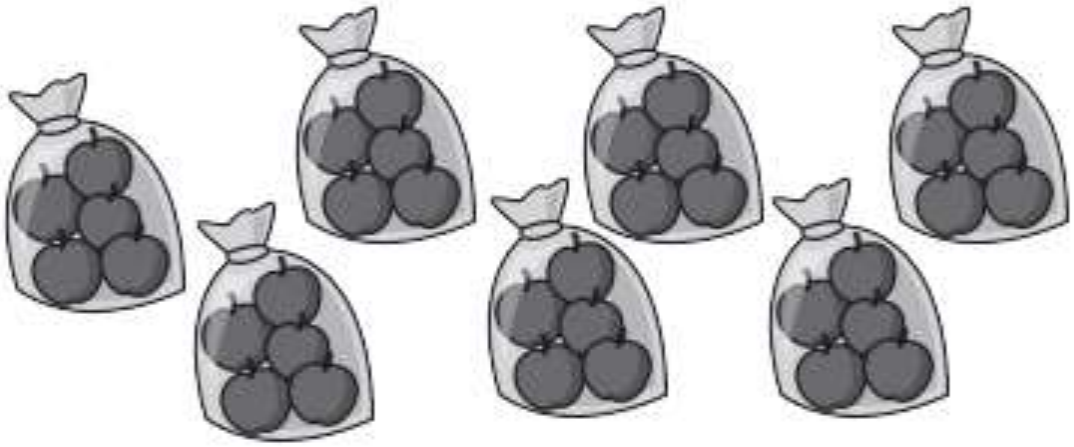

Apples come in bags of 5

Kat buys 7 bags.

How many apples does Kat buy altogether?

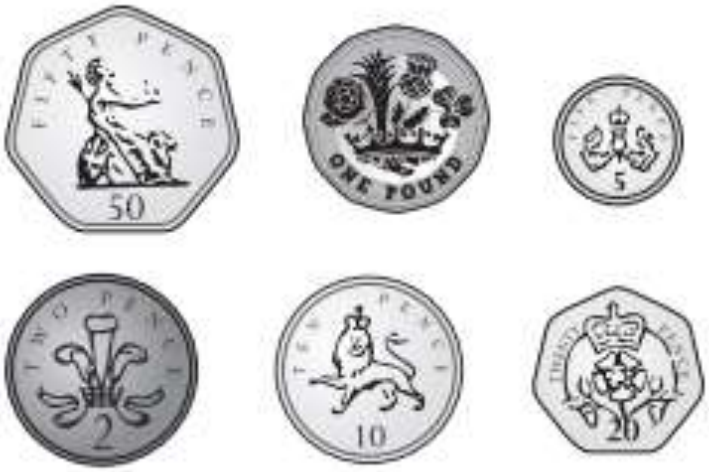

Faye has these coins.

She gives the 20p coin to Andy.

Circle the coin she gives to Andy.

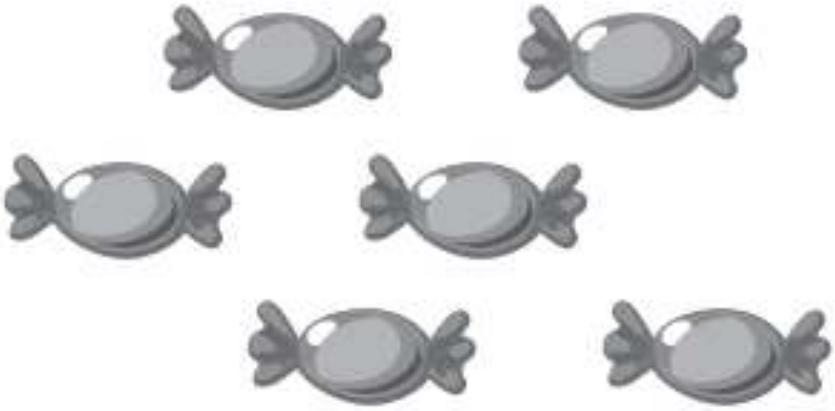

There are 18 sweets in a jar.

Andy eats some sweets.

He has these sweets left.

How many sweets did Andy eat?