LO: To be able to read scales.

Write the measurement underneath the jug.
Top tip: Don’t forget to write the measure (cm, m, ml, l)
Red

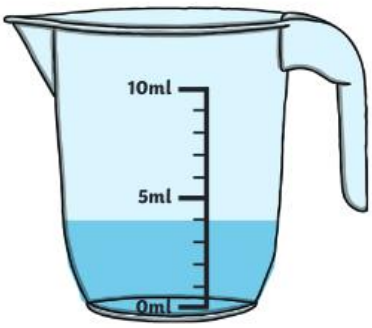

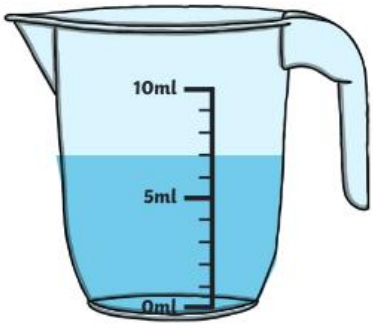

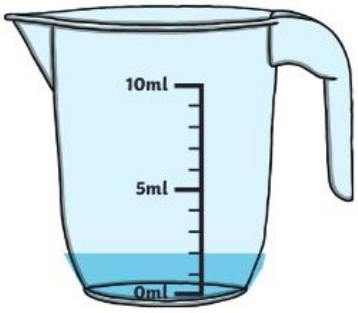

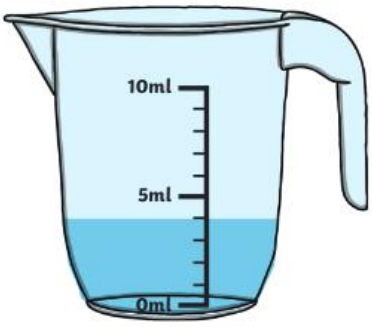

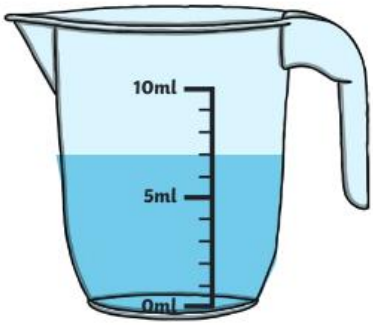

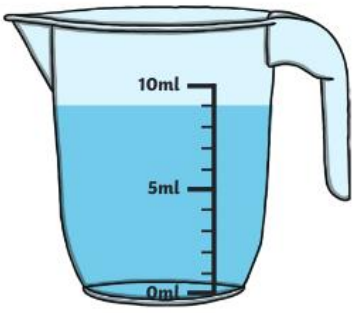

Orange

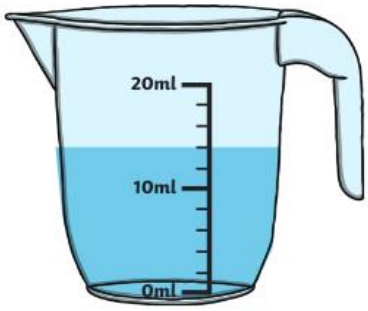

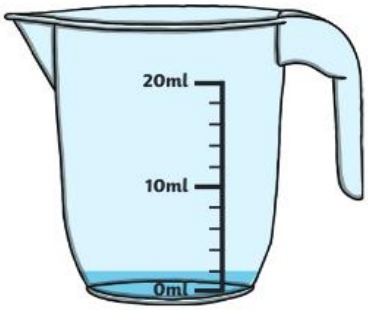

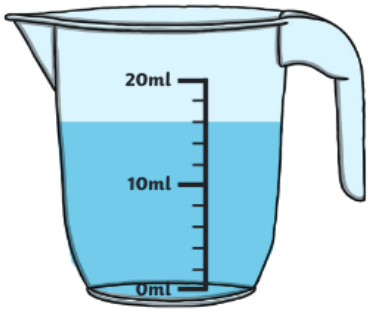

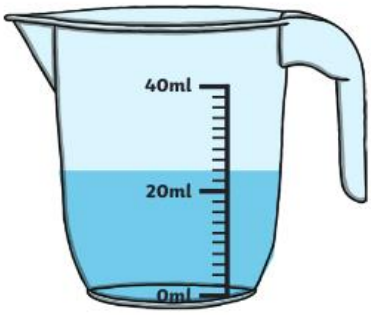

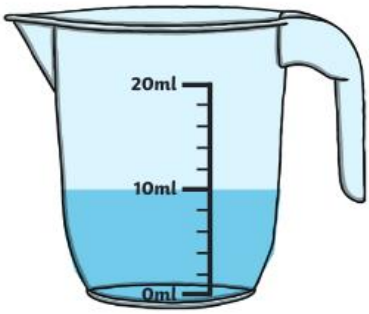

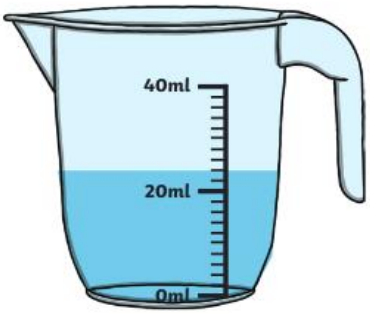

LO: To be able to read scales.

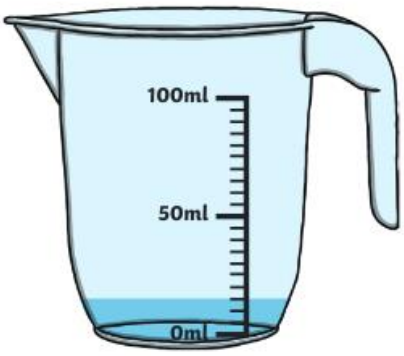

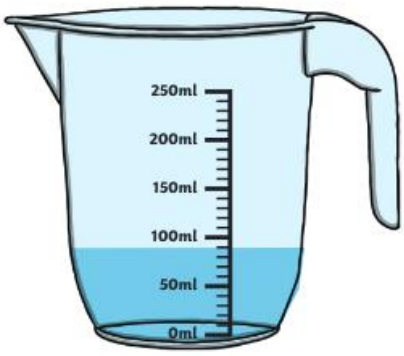

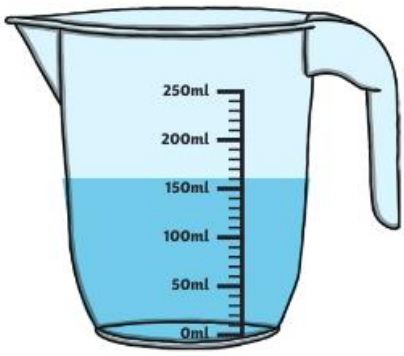

Green – Top tip: Double check what the scale is before labelling.

Purple

Top Tip: Label the different flavours first.
Write your answer as a number sentence.

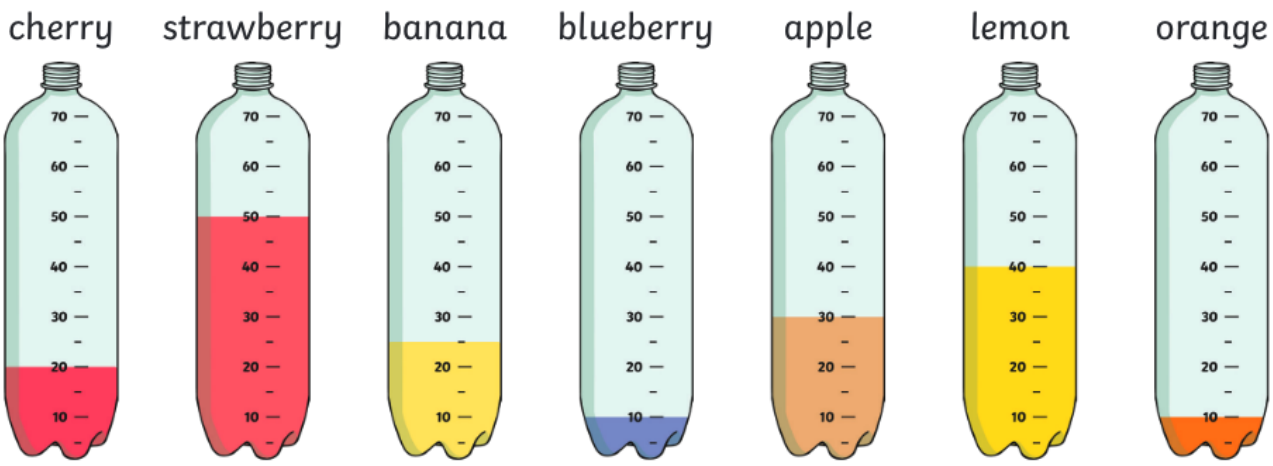

Carl, Aneesa and Amelia each have some bottles with different flavours:

They each mix together 3 different flavours to make their own fruit drink.
Carl isn't keen on fruit so he makes the smallest possible drink.
Aneesa loves fruit so she makes the largest possible drink.
Amelia makes a drink that is exactly 70ml.
Which fruits did they choose?

Carl _____

Aneesa _____

Amelia _____