Count to 100 using Gattegno chart for reference

10	20	30	40	50	60	70	80	90
1	2	3	4	5	6	7	8	9

To be able to read, write and complete addition sentences

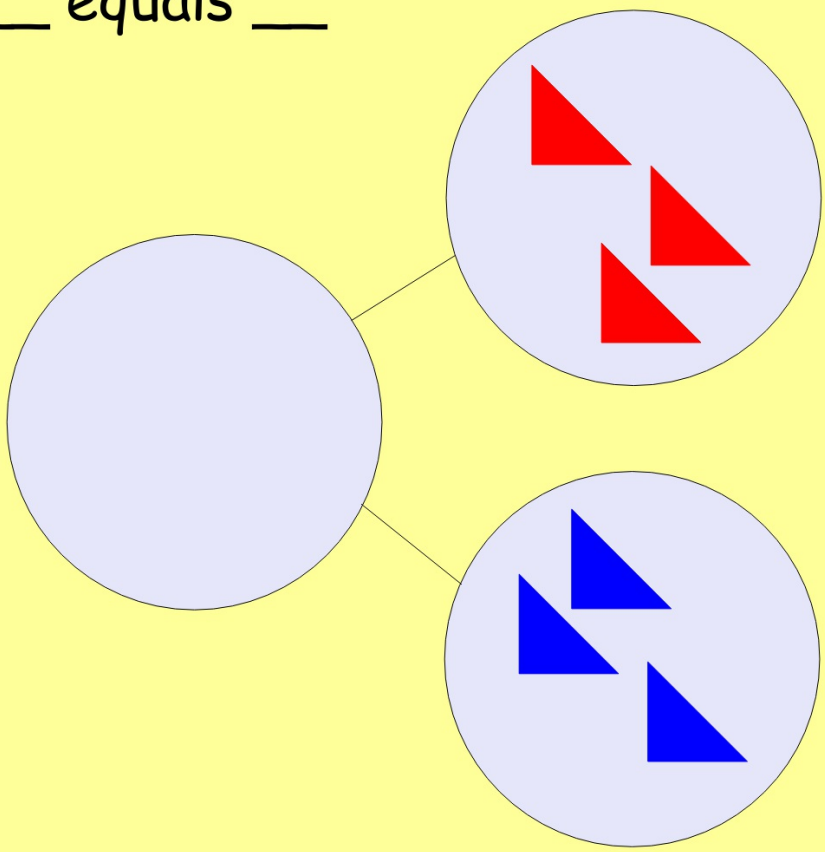

+ =

___ plus ___ equals ___

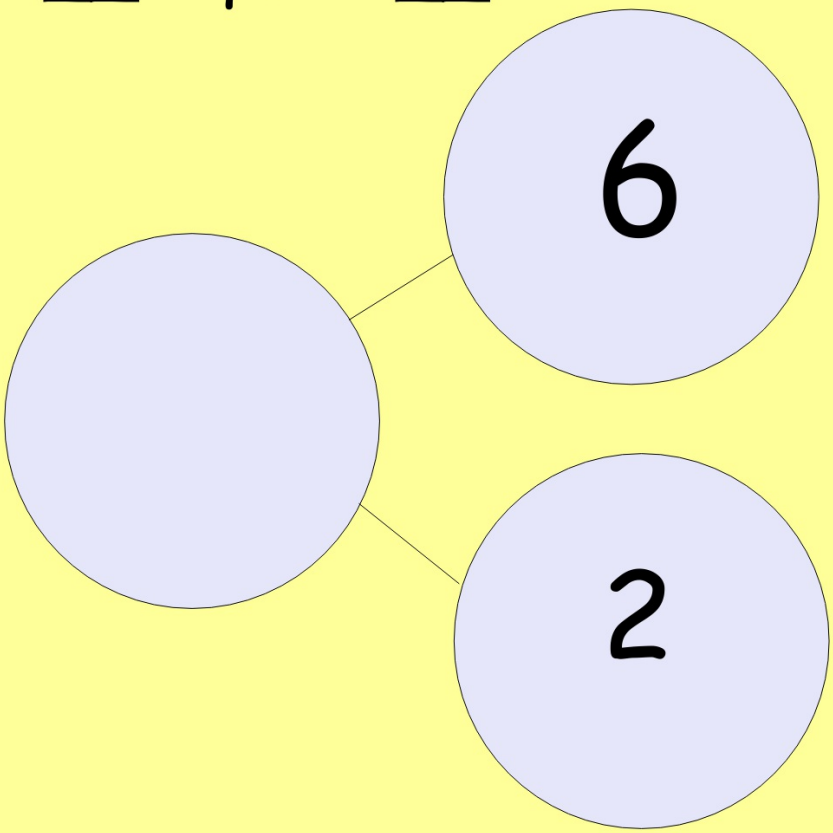

+ =

__ add __ equals __

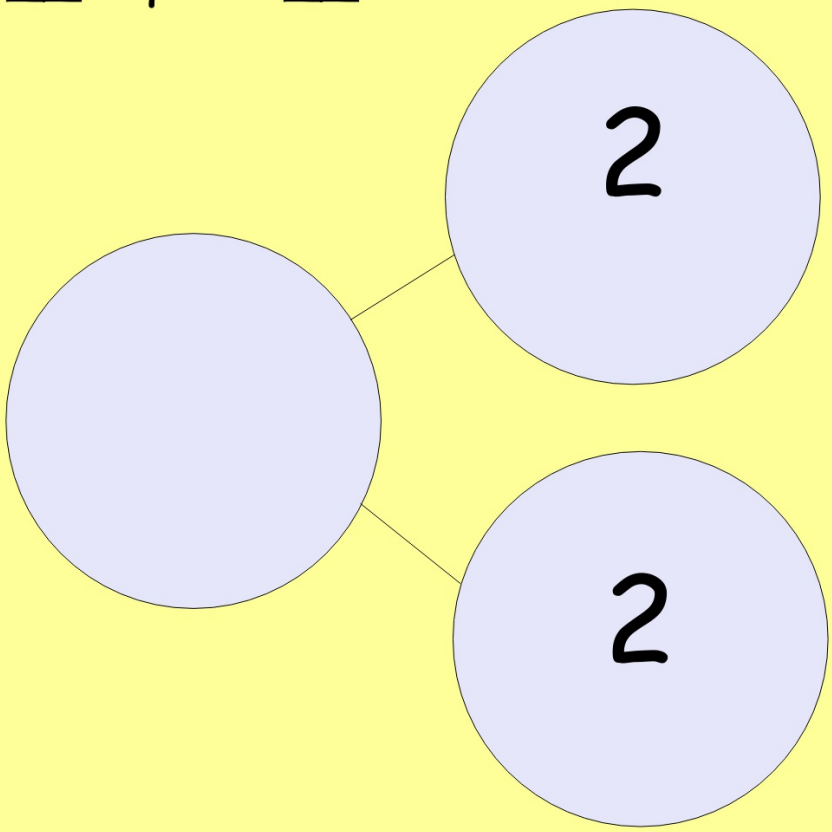

+ =

__ plus __ equals __

plus

and

add

6 + 3 =

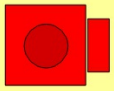

equals

is the same as

minus

take away

subtract

8 - 3 =

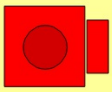

equals

is the same as

plus

and

add

4 + 5 =

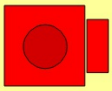

equals

is the same as

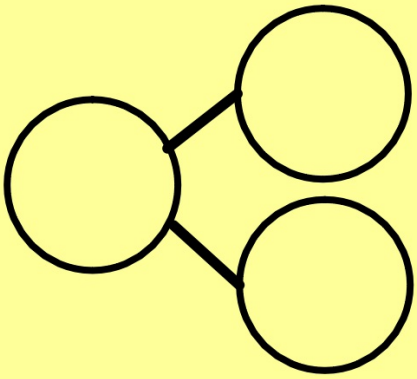

equals

minus

is the same as

subtract

take away

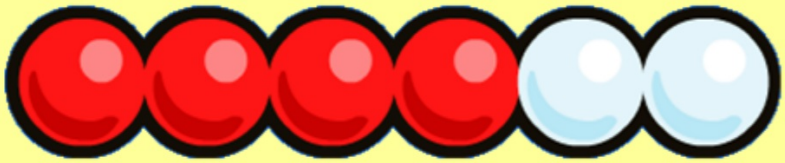

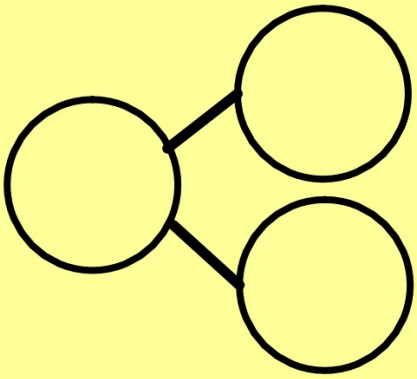

___ - ___ = ___

___ = ___ - ___

equals

and

is the same as

add

plus

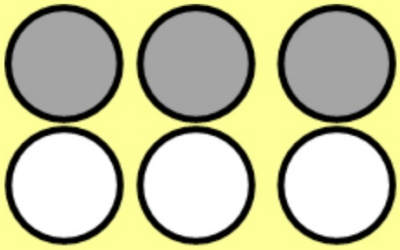

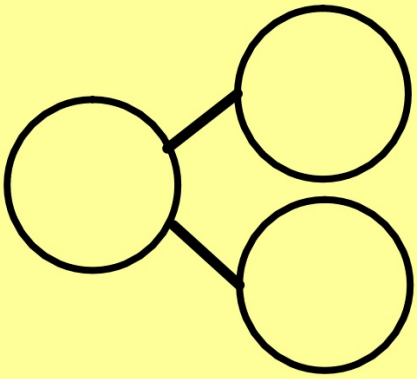

___ + ___ = ___

___ = ___ + ___

equals

and

is the same as

add

plus

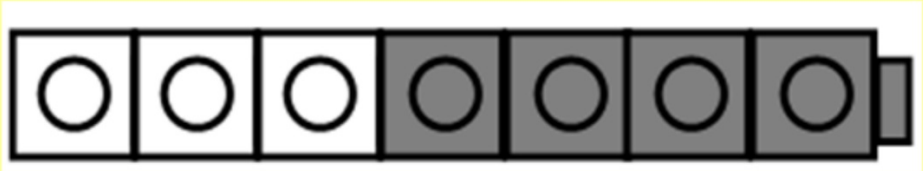

___ = ___ + ___

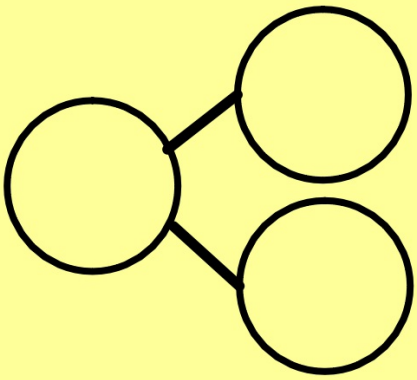

equals

and

is the same as

add

plus

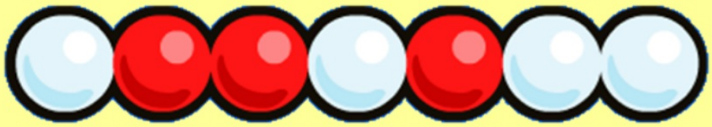

___ = ___ + ___

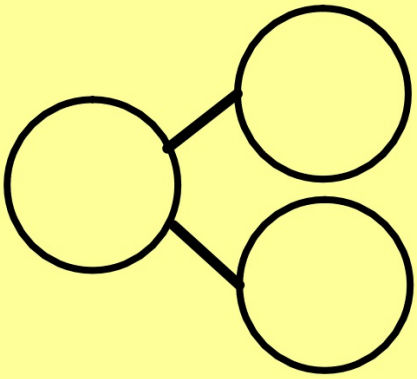

equals

and

is the same as

add

plus

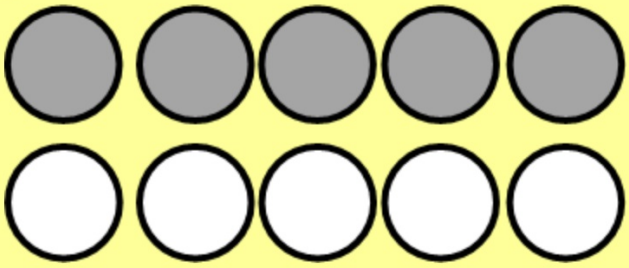

___ = ___ + ___

To be able to read, write and complete addition sentences

Success Criteria

- Read the number sentence.
- Use equipment to help find the parts or whole
- Complete the number sentence.